# Classification

**Under each animal write the phylum to which it belongs.**

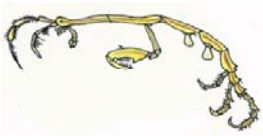

Arthropoda

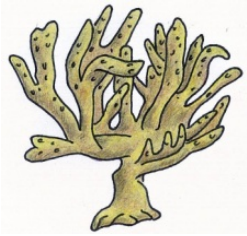

Porifera

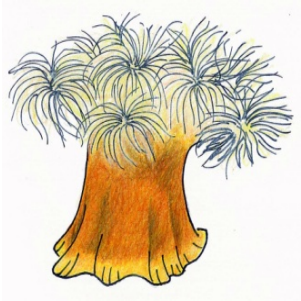

Cnidaria

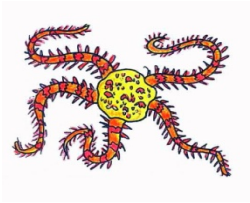

Echinodermata

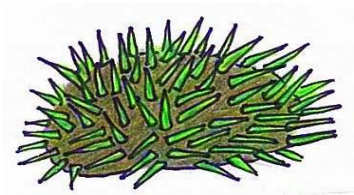

Echinodermata

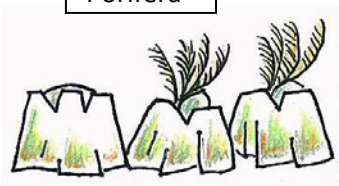

Arthropoda

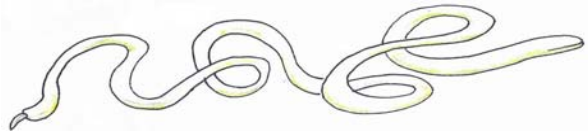

Rhynchocoela

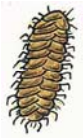

Annelida

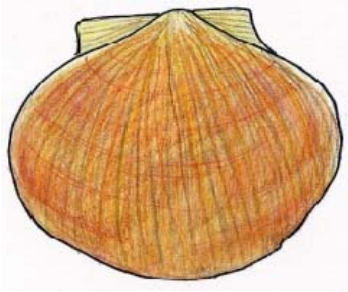

Mollusca

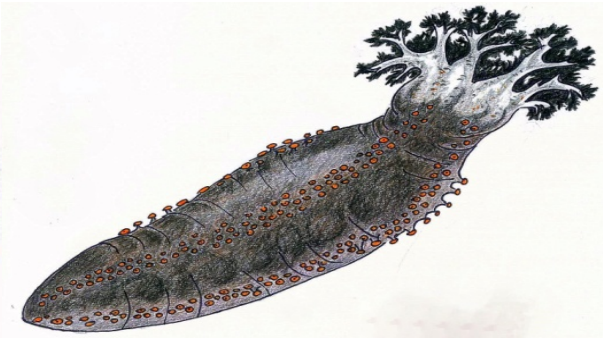

Echinodermata

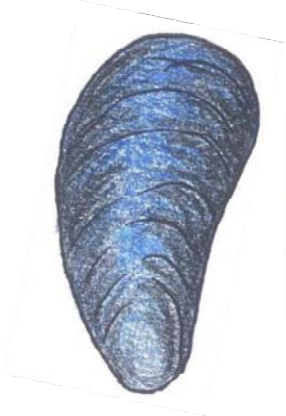

Mollusca

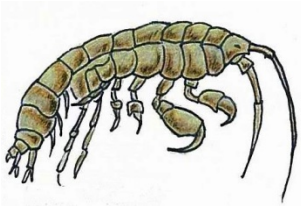

Arthropoda

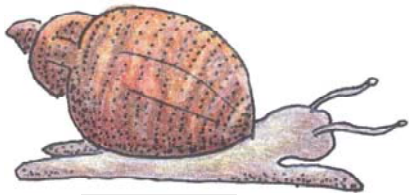

Mollusca

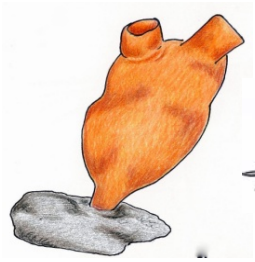

Chordata

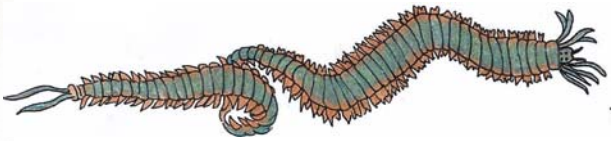

Annelida

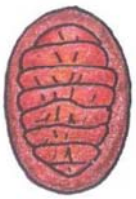

Mollusca

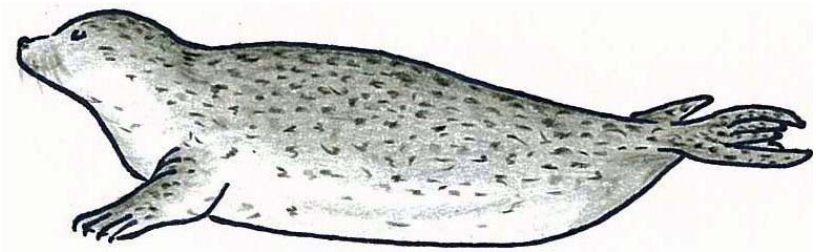

Chordata

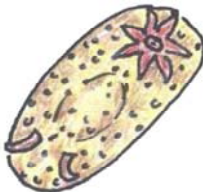

Mollusca

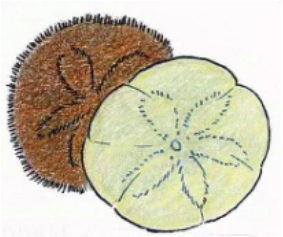

Echinodermata